SPRING DISTRICT 2022-2023

A+ ACADEMICS

University Interscholastic League

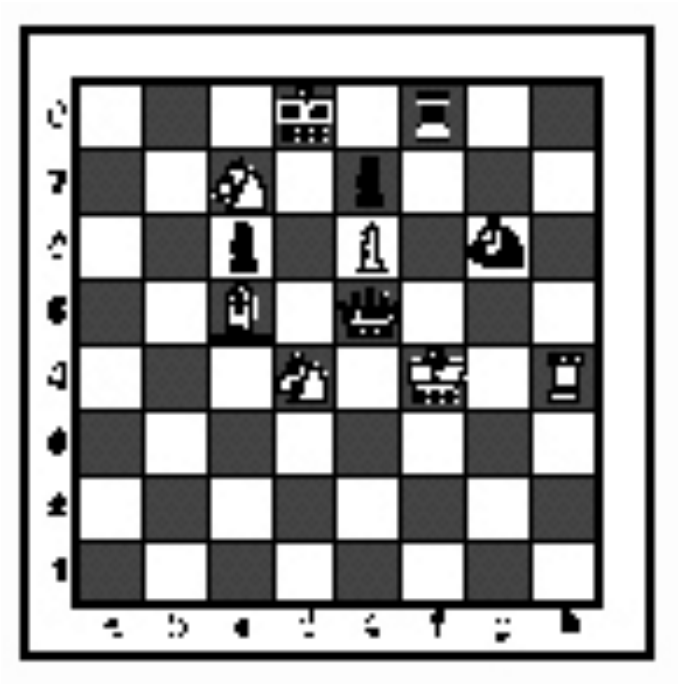

Chess Puzzle Solving

grades 4 & 5

DO NOT OPEN TEST
UNTIL TOLD TO DO SO

How to read and answer questions on this test

• To answer the questions on this test, you'll need to know how to read chess moves. It's simple to do.

• Every square on the board has an "address" made up of a letter and a number.

a8	b8	c8	d8	e8	f8	g8	h8
a7	b7	c7	d7	e7	f7	g7	h7
a6	b6	c6	d6	e6	f6	g6	h6
a5	b5	c5	d5	e5	f5	g5	h5
a4	b4	c4	d4	e4	f4	g4	h4
a3	b3	c3	d3	e3	f3	g3	h3
a2	b2	c2	d2	e2	f2	g2	h2
a1	b1	c1	d1	e1	f1	g1	h1

Piece Names	**Each chessman can also be represented by a symbol, except for the pawn.** (Figurine Notation)
King	♔
Queen	♕
Rook	♖
Bishop	♗
Knight	♘
Pawn	**a-h** (We write the file it's on.)

• To make them easy to read, the questions on this test use the figurine piece symbols on the right, above.

• When answering the puzzle questions, remember that white pawns move "up" the diagrams. Black pawns move "down" the diagrams.

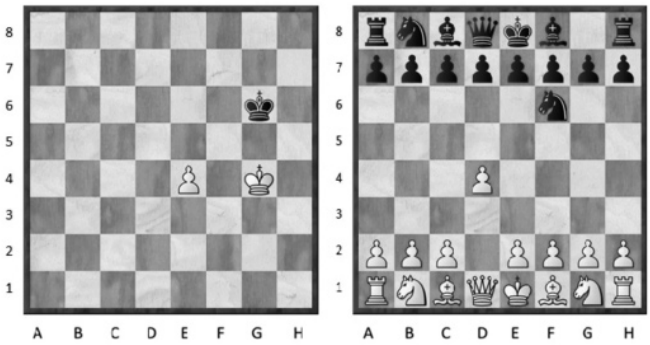

At right are two sample moves.

If you look closely at the diagrams in the questions below, you'll see that the frame around the diagram labels the ranks (1-8) and files (a-h) to help you.

White has just played **e4**. Black has just

#1.

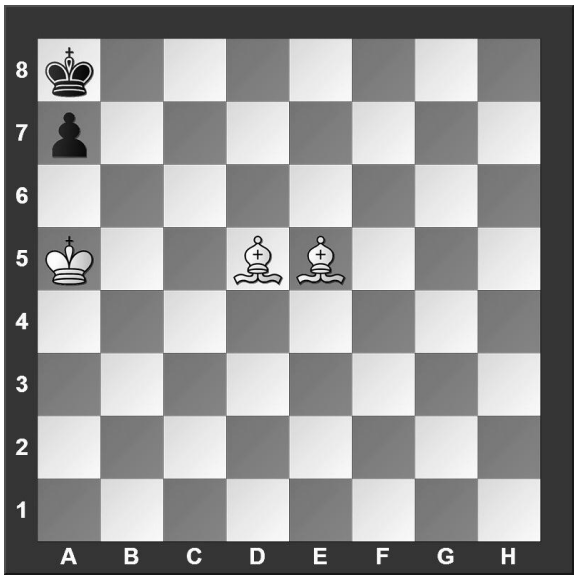

Black to move

What term best describes this situation?

a) Black is in checkmate.
b) Black is in stalemate.
c) Black is in check.
d) None of the above.

#2.

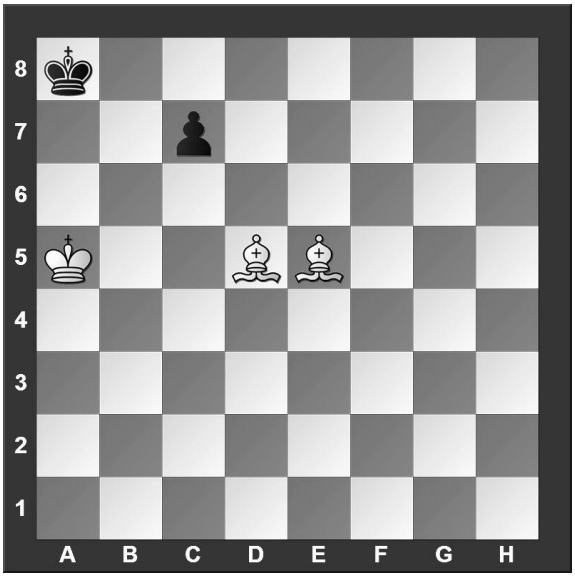

Black to move

What term best describes this situation?

a) Black is in checkmate.
b) Black is in stalemate.
c) Black is in check.
d) None of the above.

#3.

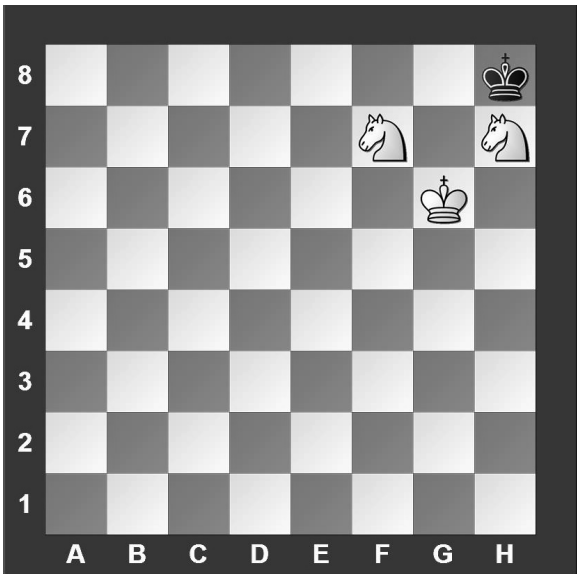

Black to move

What term best describes this situation?

a) Black is in checkmate.
b) Black is in stalemate.
c) Black is in check.
d) None of the above.

#4.

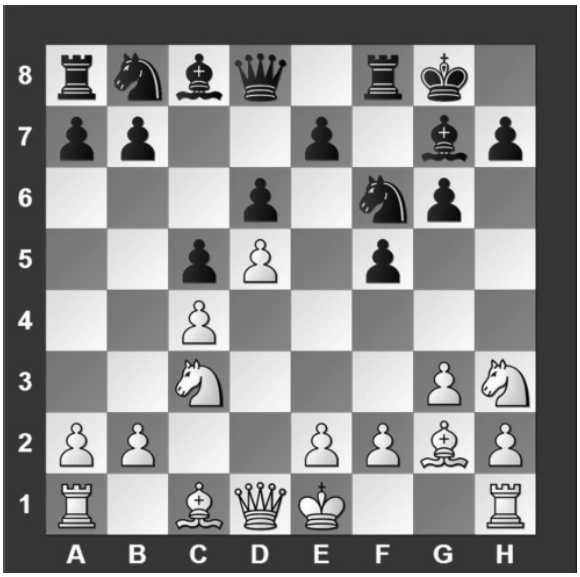

White to move

Black just played c7 to c5. Which pawn can be captured?

a) Black's b-pawn
b) Black's d-pawn
c) Black's c-pawn
d) All of the above

#5.

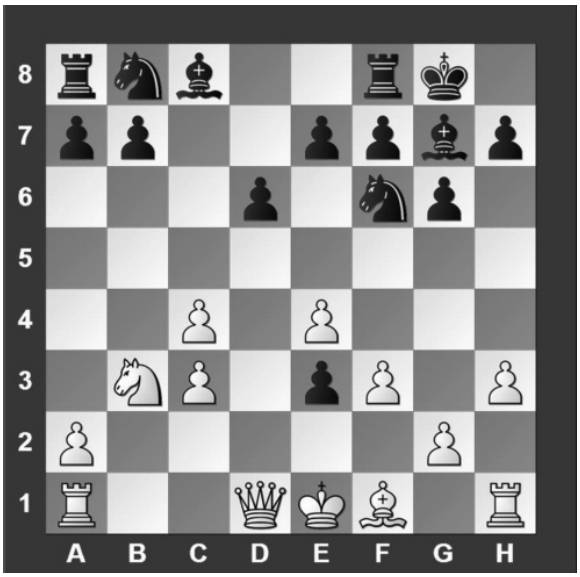

Which side has material advantage?

a) White
b) It is even.
c) Black
d) It is not possible to tell.

#6. White to move

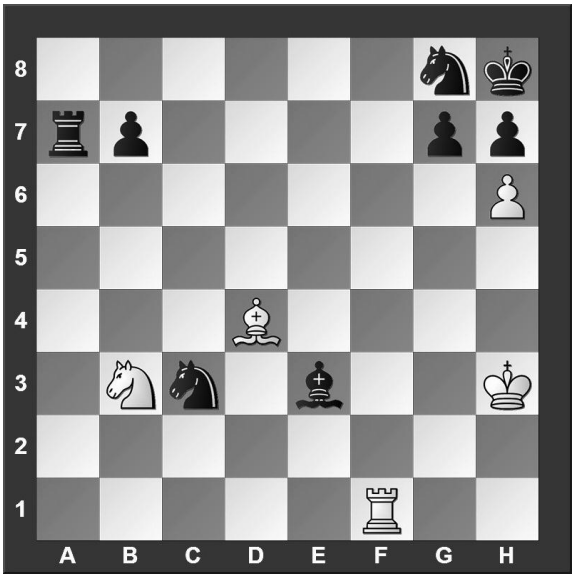

Which piece White should capture?

a) Rook.
b) Knight.
c) Pawn.
d) Bishop.

#7. White to move

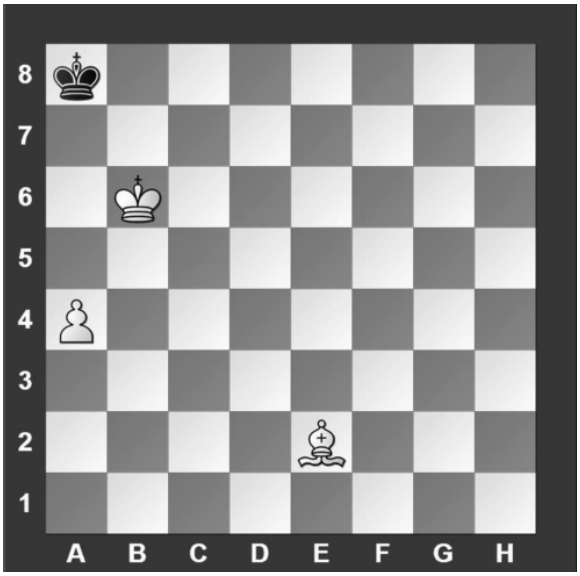

With the best play, what is the outcome of the game?

a) White wins
b) Black wins
c) Draw
d) Impossible to tell

#8. White to move

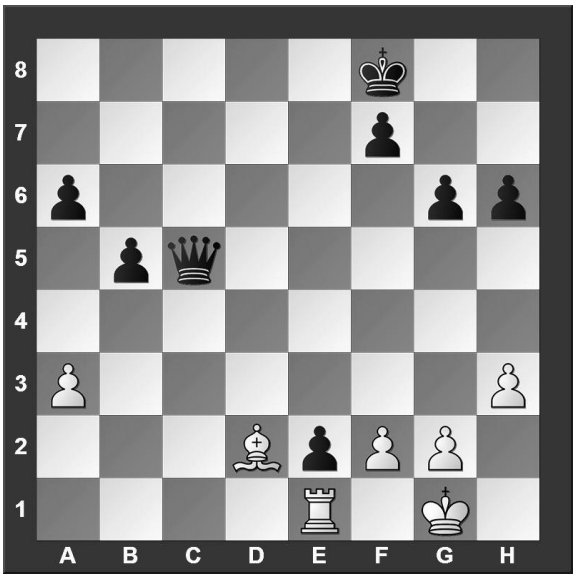

What is White's best move?

a) ♖×**e2**
b) ♘×**h6**
c) ♘**b4**
d) **a4**

#9. White to move

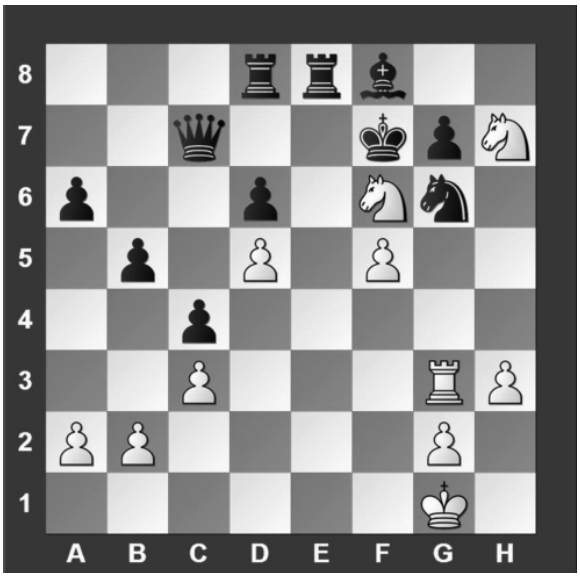

White can checkmate Black in two moves, what's the *first* move?

a) **f×g6**
b) ♖**e3**
c) ♖×**g6**
d) ♘**g5**

#10. White to move

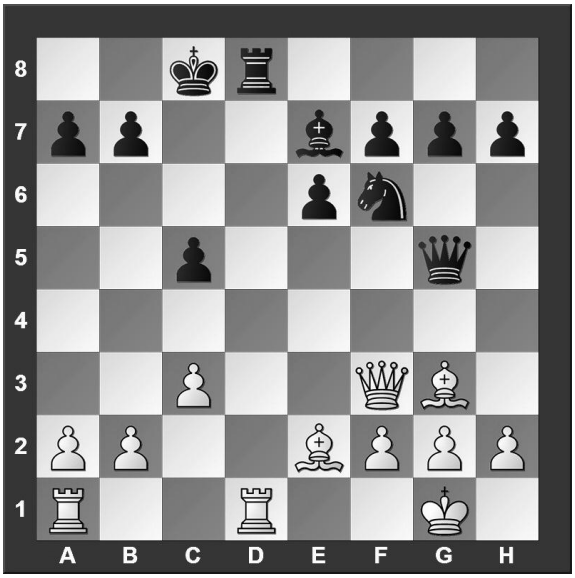

If White can checkmate Black in two moves, what is the *first* move?

a) ♗**a6**
b) ♕**c6**
c) ♖×**d8**
d) ♕×**f6**

#11. White to move

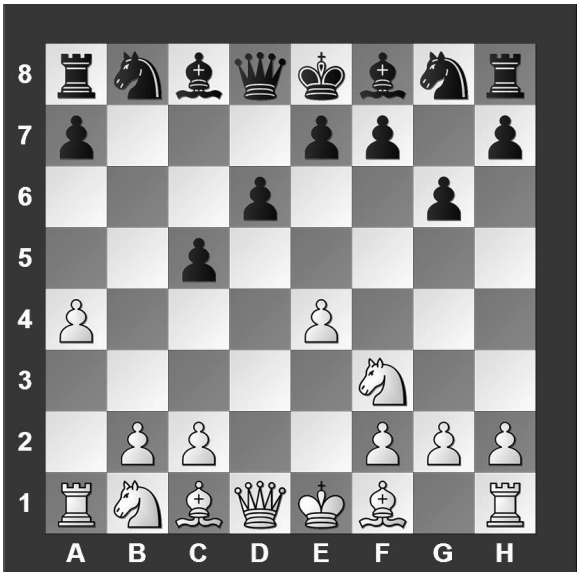

What is White's best move?

a) ♗**b5**
b) ♘**c3**
c) ♕**d5**
d) **a5**

#12. White to move

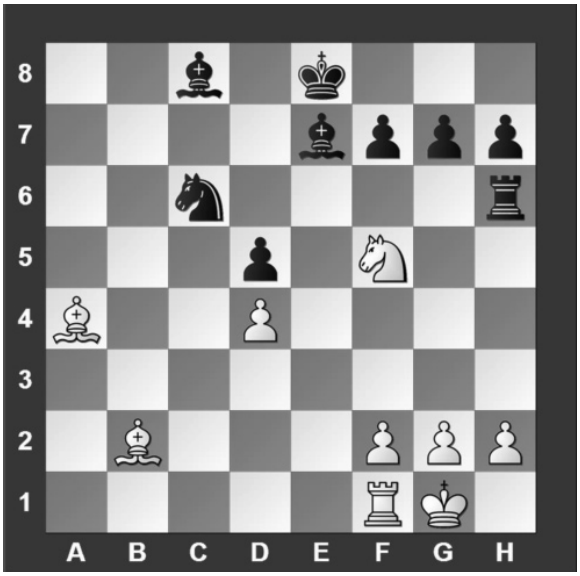

What piece should White capture?

a) Black's Knight
b) Black's Rook
c) Black's Bishop
d) Black's Pawn

#13. White to move

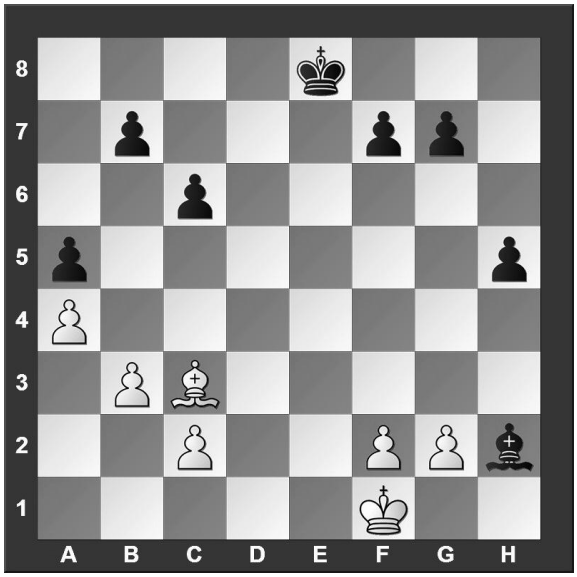

What is White's best move?

a) **g3**
b) ♗×**a5**
c) ♗×**g7**
d) ♔**e2**

#14. White to move

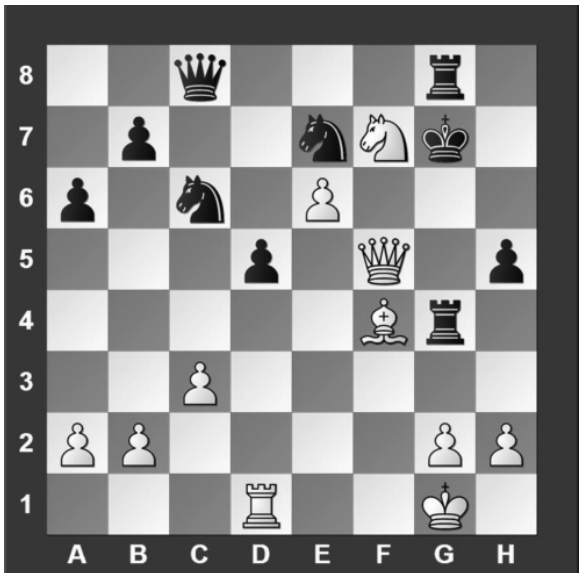

What is White's best move?

a) ♕×**g4**
b) ♗**h6**
c) ♗**e5**
d) ♘**h6**

#15. Black to move

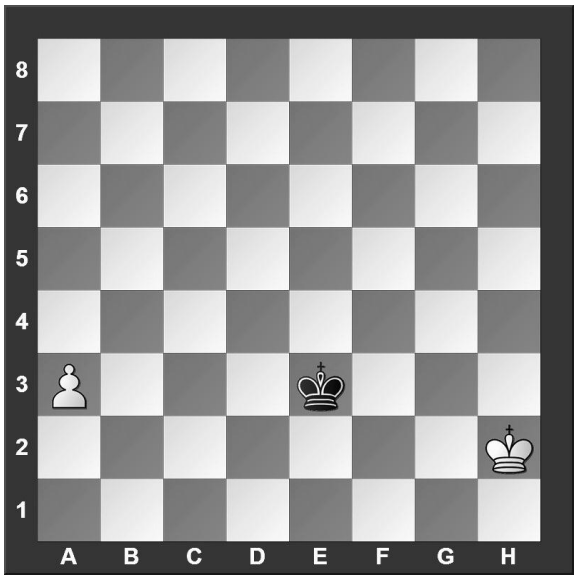

What is the outcome of the game?

a) White wins.
b) Black wins.
c) Draw.
d) It is not possible to tell.

#16. White to move

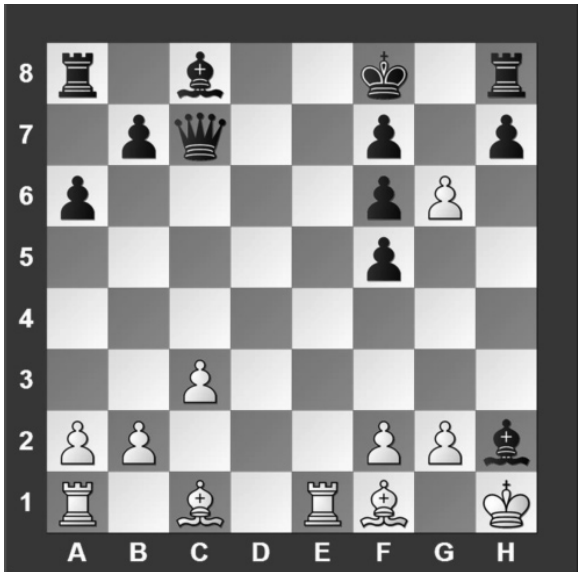

White can checkmate Black in two moves, what is the *second* move?

a) ♖**e8**
b) **g**×**f7**
c) **g**×**h7**
d) **g7**

#17. White to move

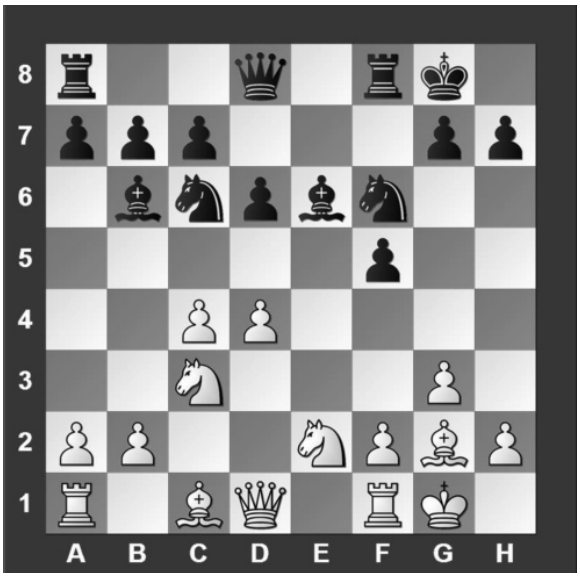

What is White's best move?

a) ♘f4
b) ♘d5
c) ♘b5
d) d5

#18. White to move

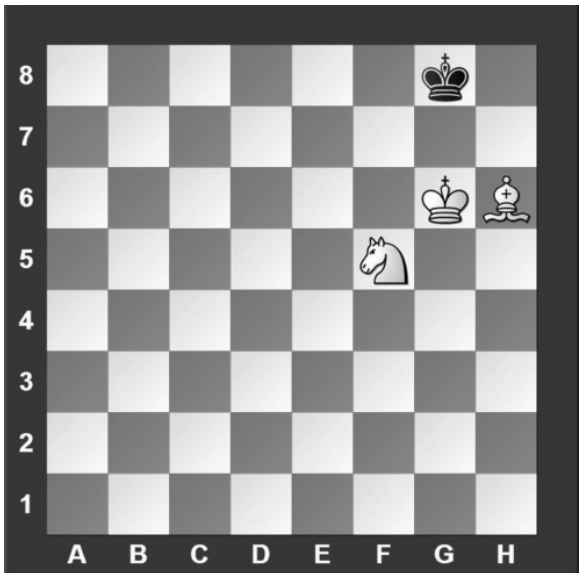

With the best play, how many moves will it take White to checkmate Black?

a) 1
b) 2
c) 3
d) 4

#19. White to move

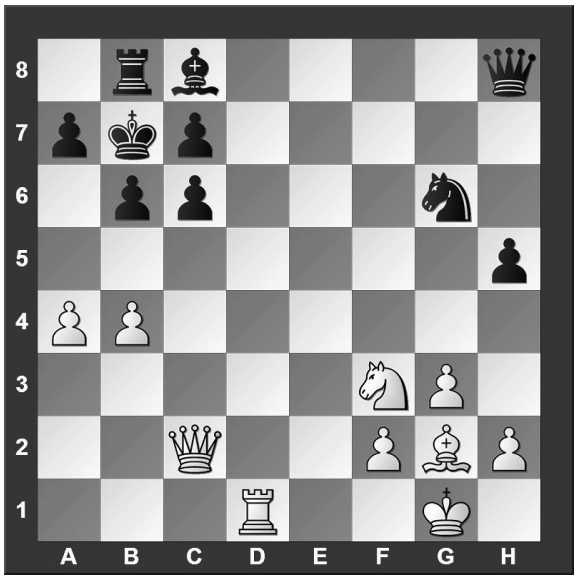

If White can checkmate Black in two moves, what is the first move?

a) ♘e5
b) ♗f1
c) ♕c6
d) ♖d8

#20. White to move

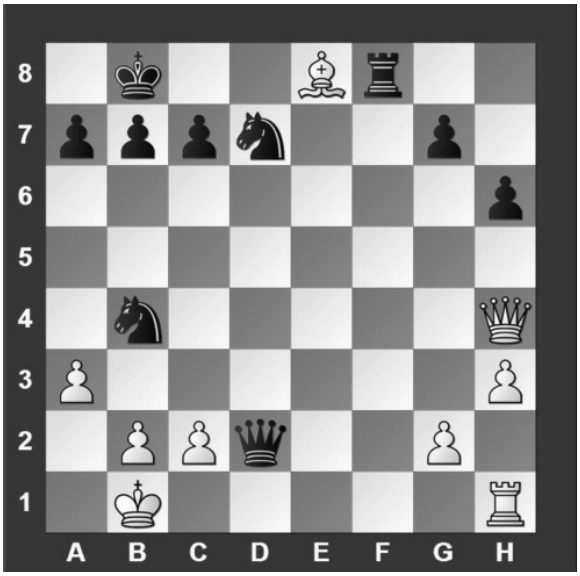

What is White's best move?

a) ♕d8
b) ♕e7
c) ♕×b4
d) ♖e1

University Interscholastic League
A+ Chess Puzzle Contest
2022-2023 Spring — Grades 4 & 5

ANSWER KEY

Test

1. A
2. C
3. C
4. C
5. A
6. C
7. A
8. C
9. A
10. B
11. C
12. B
13. A
14. B
15. C
16. A
17. D
18. B
19. C
20. A

Tiebreaker

1. C
2. D
3. C
4. C
5. A
6. C
7. D
8. B