FALL/WINTER DISTRICT 2022-2023

A+ ACADEMICS

University Interscholastic League

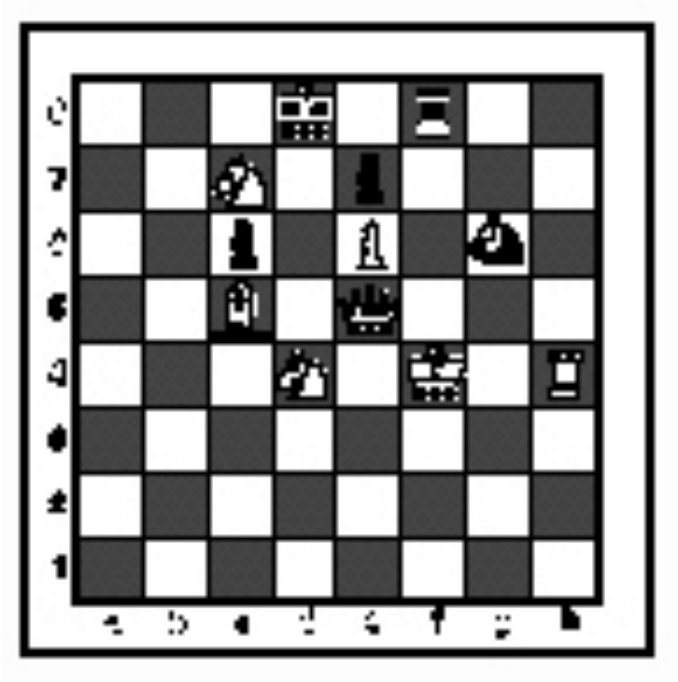

Chess Puzzle Solving

grades 4 & 5

DO NOT OPEN TEST
UNTIL TOLD TO DO SO

How to read and answer questions on this test

• To answer the questions on this test, you'll need to know how to read chess moves. It's simple to do.

• Every square on the board has an "address" made up of a letter and a number.

a8	b8	c8	d8	e8	f8	g8	h8
a7	b7	c7	d7	e7	f7	g7	h7
a6	b6	c6	d6	e6	f6	g6	h6
a5	b5	c5	d5	e5	f5	g5	h5
a4	b4	c4	d4	e4	f4	g4	h4
a3	b3	c3	d3	e3	f3	g3	h3
a2	b2	c2	d2	e2	f2	g2	h2
a1	b1	c1	d1	e1	f1	g1	h1

Piece Names	Each chessman can also be represented by a symbol, except for the pawn. (Figurine Notation)
King	♔
Queen	♕
Rook	♖
Bishop	♗
Knight	♘
Pawn	**a-h** (We write the file it's on.)

• To make them easy to read, the questions on this test use the figurine piece symbols on the right, above.

• When answering the puzzle questions, remember that white pawns move "up" the diagrams. Black pawns move "down" the diagrams.

At right are two sample moves.

If you look closely at the diagrams in the questions below, you'll see that the frame around the diagram labels the ranks (1-8) and files (a-h) to help you.

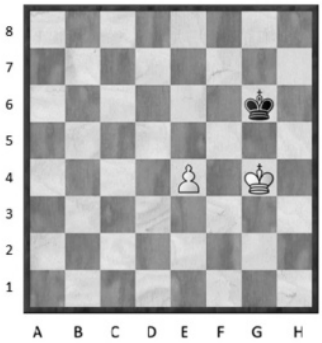

White has just played **e4**.

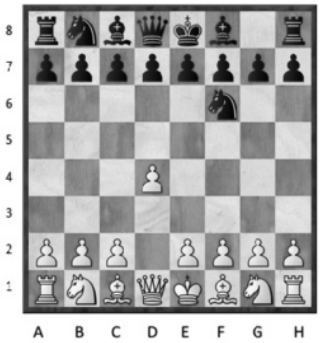

Black has just played ... **Nf6**.

#1.

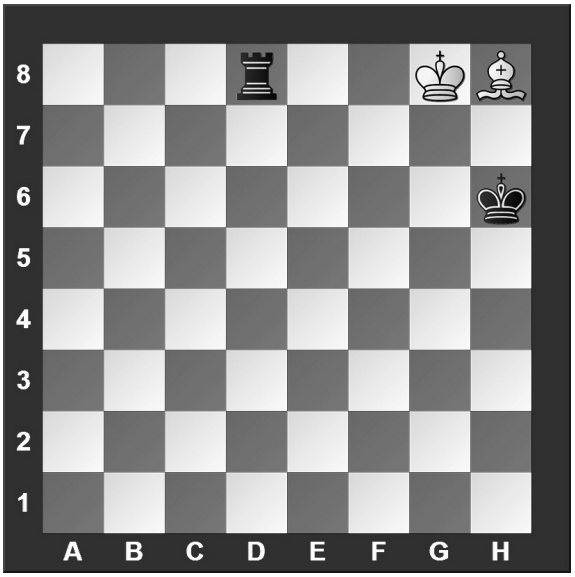

White to move

What term best describes this situation?

a) White is in checkmate.
b) White is in stalemate.
c) White is in check.
d) None of the above.

#2.

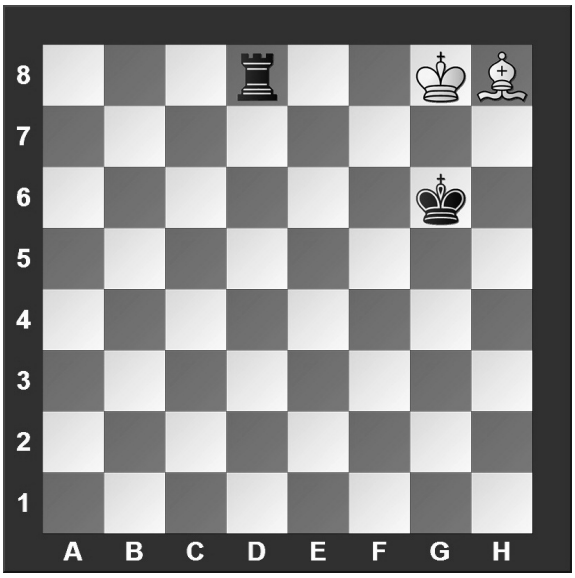

White to move

What term best describes this situation?

a) White is in checkmate.
b) White is in stalemate.
c) White is in check.
d) None of the above.

#3.

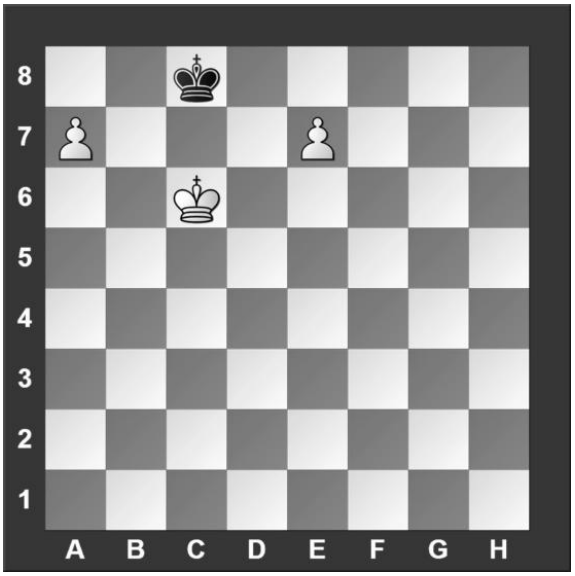

Black to move

What term best describes this situation?

a) Black is in checkmate.
b) Black is in stalemate.
c) Black is in check.
d) None of the above.

#4.

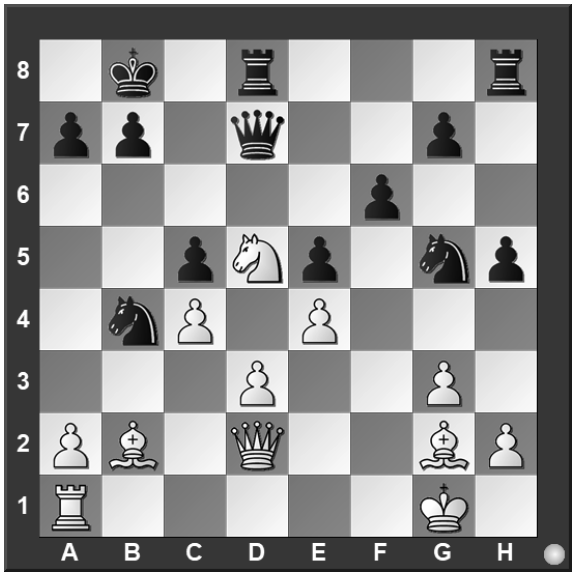

White to move

Which side has material advantage?

a) White.
b) Black.
c) It's even.
d) It's not possible to tell.

#5.

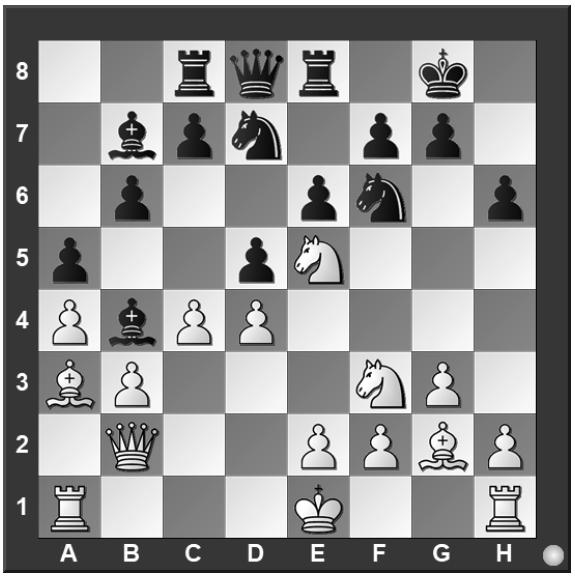

White to move

Which move is possible for White?

a) Short Castle .
b) Long Castle.
c) To capture the bishop.
d) To capture the knight.

#6.

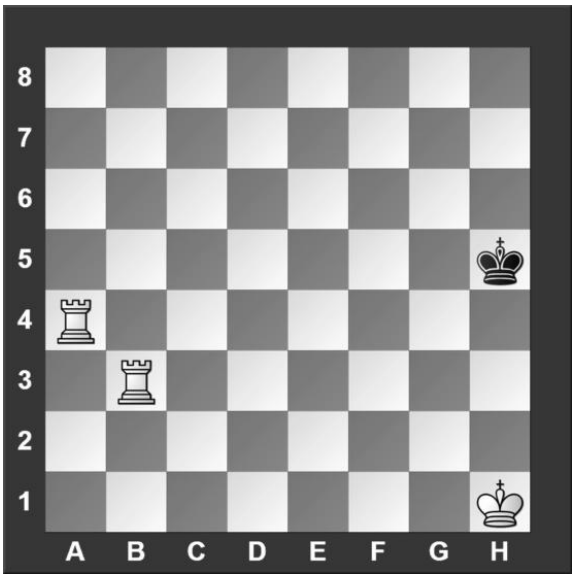

White to move

How many moves does it take to checkmate Black?

a) 1
b) 2
c) 3
d) 4

#7.

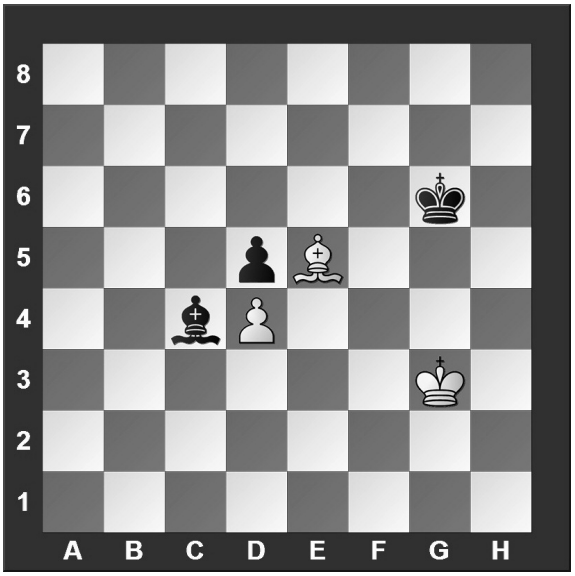

White to move

What is the outcome of the game?

a) White wins.
b) Black wins.
c) Draw.
d) It is not possible to tell.

#8.

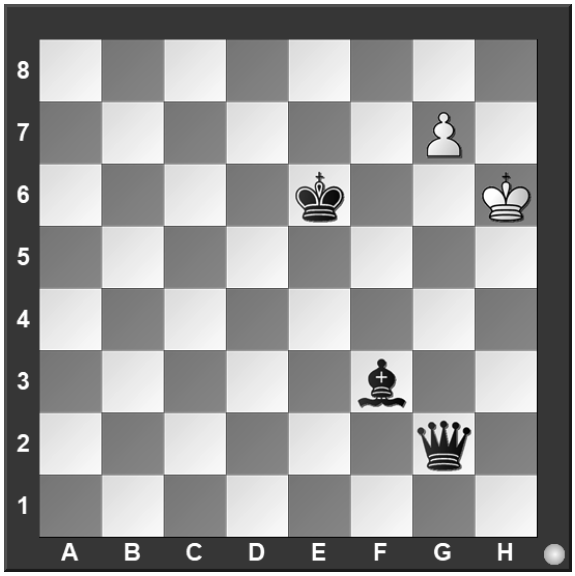

White to move

What piece should White promote to?

a) Queen
b) Rook
c) Bishop
d) Knight

#9.

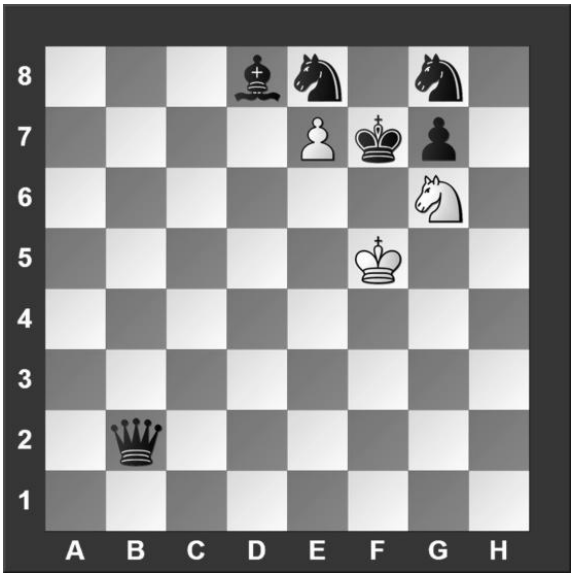

White to move

What piece should White promote to?

a) Queen
b) Knight
c) Rook
d) White can not promote

#10.

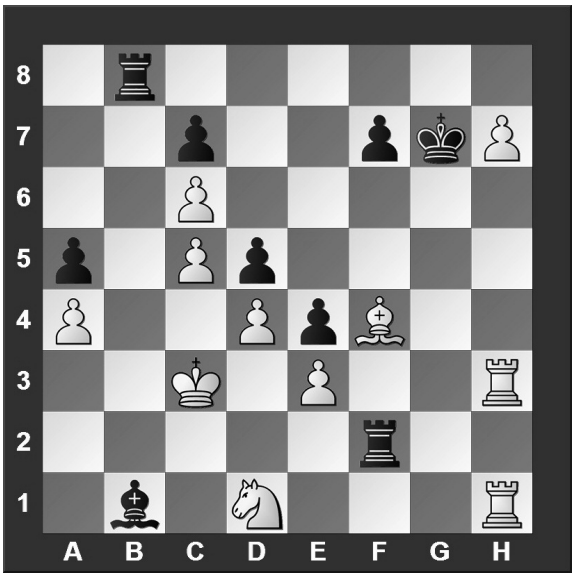

Black to move

What is Black's best move?

a) ♖b3
b) ♖c2
c) ♔h8
d) ♗c2

#11.

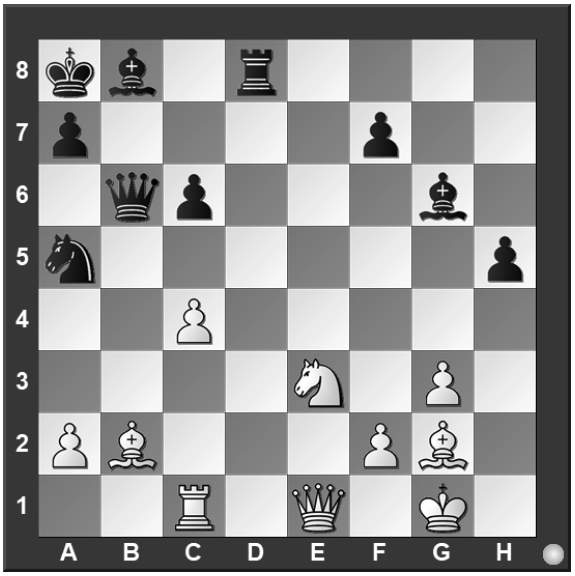

White to move

What is White's best move?

a) ♕×a5
b) c5
c) ♗c3
d) ♗f6

#12.

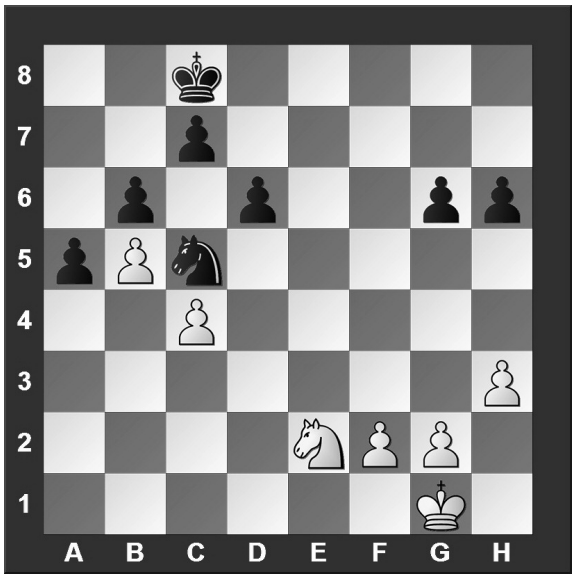

White to move

Black just played a7 to a5. What pawn can be captured?

a) Black's b-pawn.
b) Black's a-pawn.
c) Black's d-pawn.
d) Black's g-pawn.

#13.

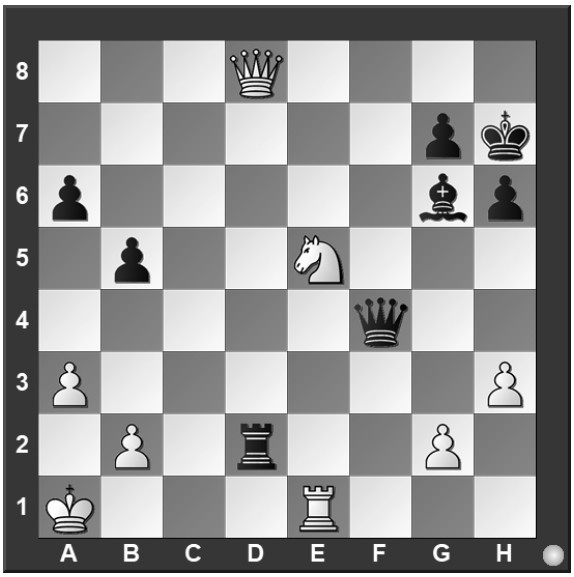

White to move

What is White's best move?

a) ♘**d7**
b) ♕**h8**
c) ♘×**g6**
d) ♕**b6**

#14.

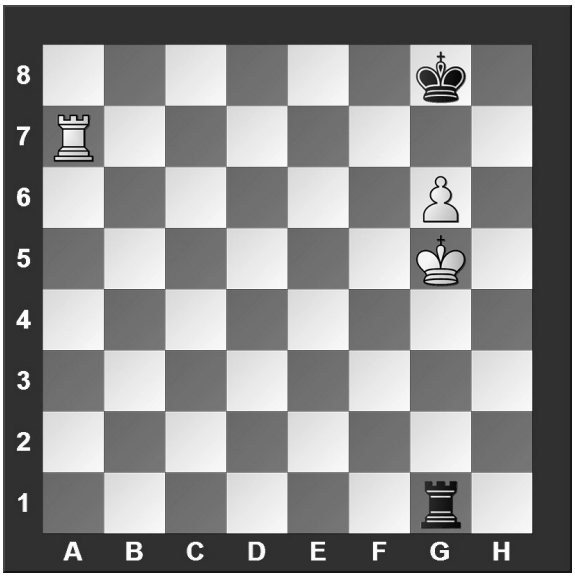

White to move

What is the outcome of the game?

a) White wins.
b) Black wins.
c) Draw.
d) It is not possible to tell.

#15.

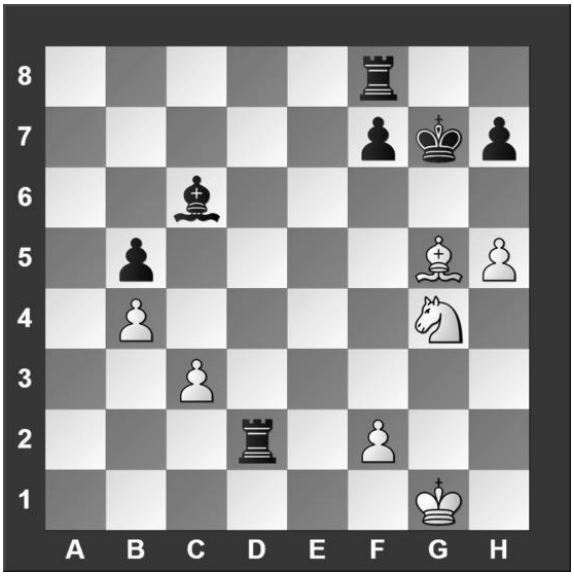

White to move

If White can checkmate Black in two moves, what's the first move?

a) ♗**f6**
b) ♗**h6**
c) **h6**
d)) White can't checkmate Black in two moves.

#16.

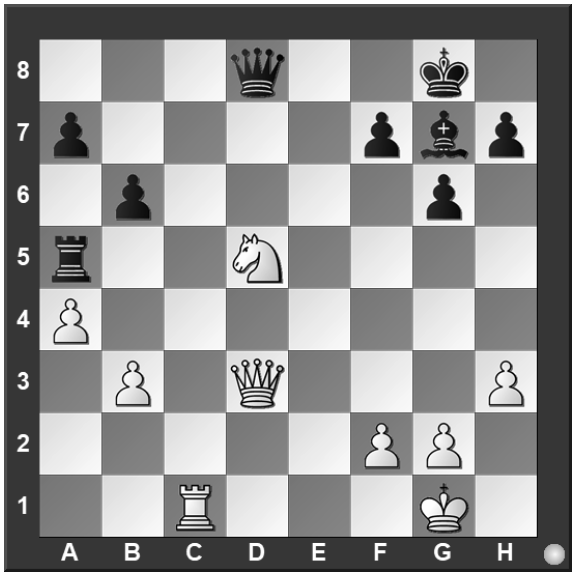

White to move

What is White's best move?

a) ♖**d1**
b) ♘**f4**
c) ♘**e7**
d) ♖**c8**

#17.

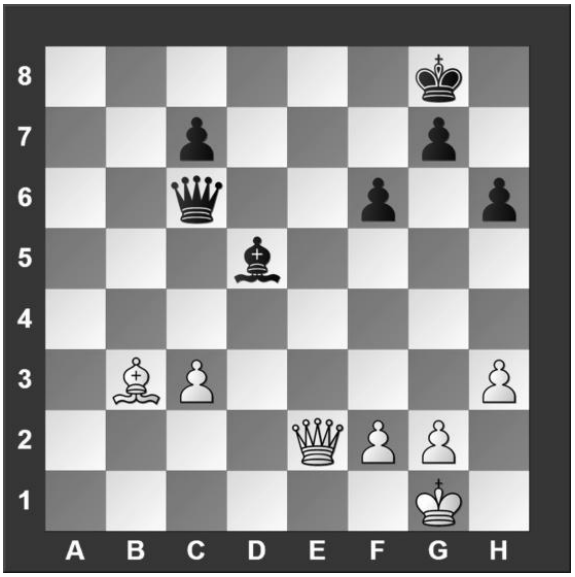

White to move

What is White's best move?

a) ♕e6
b) ♕c4
c) ♕a6
d) ♕e4

#18.

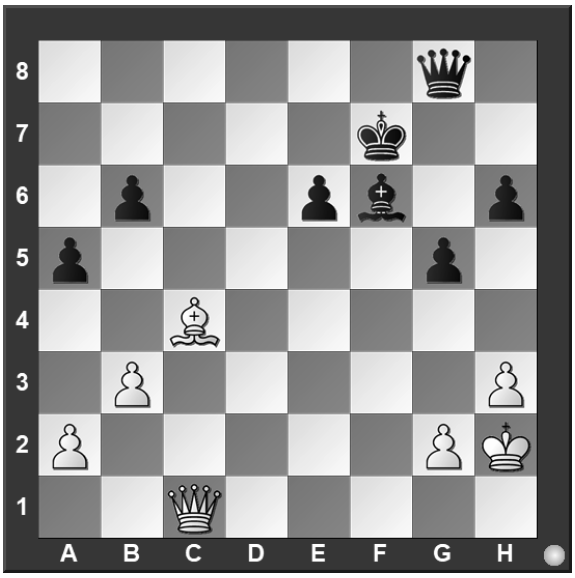

White to move

What is White's best move?

a) ♕e3
b) ♗×e6
c) ♕d2
d) ♕e1

#19.

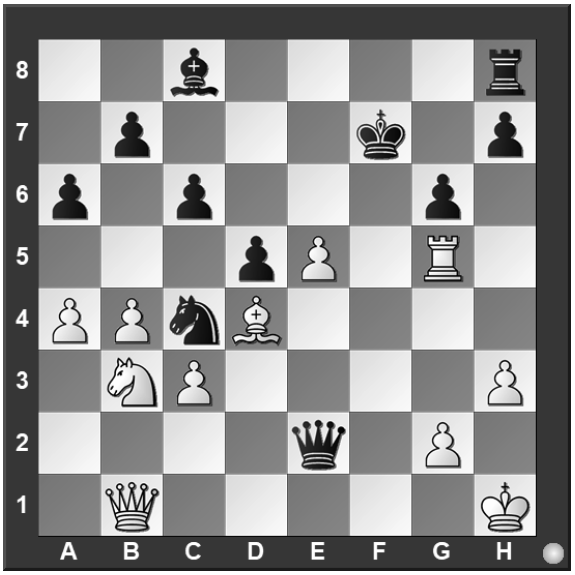

White to move

What is White's best move?

a) e6
b) ♖g3
c) ♘c5
d) a5

#20.

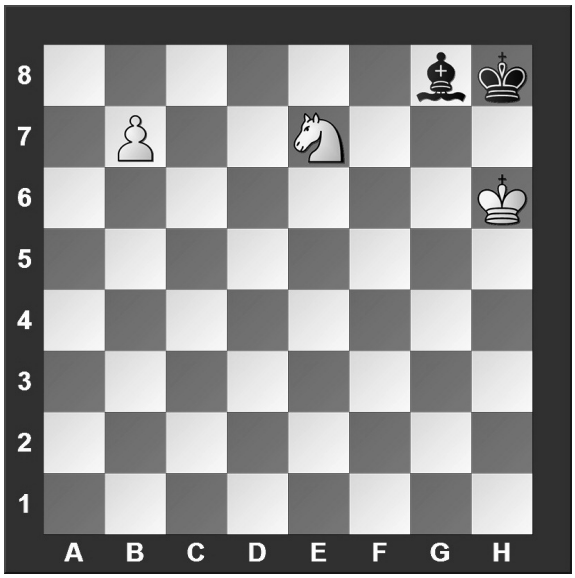

White to move

What piece shoud White promote to?

a) Rook.
b) Queen.
c) Bishop.
d) Knight.

University Interscholastic League
A+ Chess Puzzle Contest
2022-2023 Fall/Winter — Grades 4 & 5

ANSWER KEY

Test

1. C
2. A
3. B
4. B
5. C
6. B
7. C
8. A
9. B
10. B
11. A
12. B
13. B
14. C
15. A
16. D
17. D
18. B
19. A
20. C

Tiebreaker

1. B
2. C
3. C
4. C
5. B
6. D
7. A
8. C