FALL/WINTER DISTRICT 2018-2019

A+ ACADEMICS

University Interscholastic League

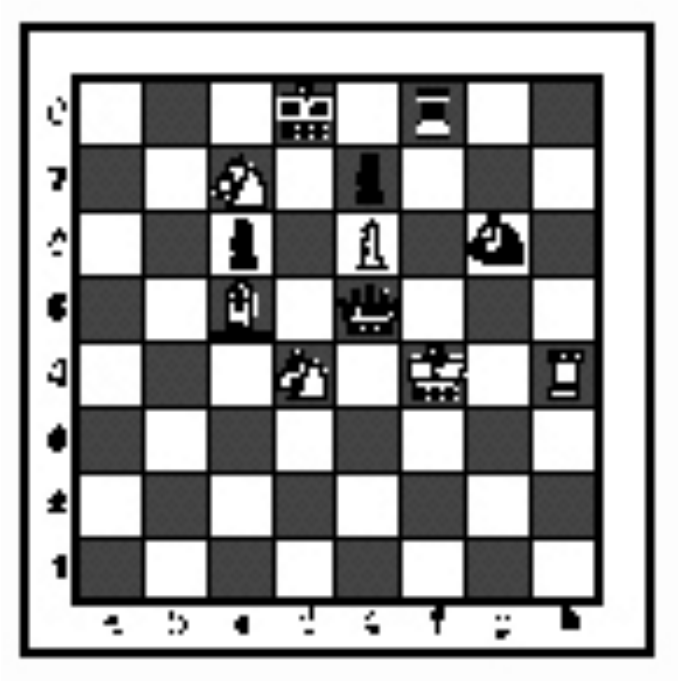

Chess Puzzle Solving

grades 4 & 5

DO NOT OPEN TEST
UNTIL TOLD TO DO SO

How to read and answer questions on this test

• To answer the questions on this test, you'll need to know how to read chess moves. It's simple to do.

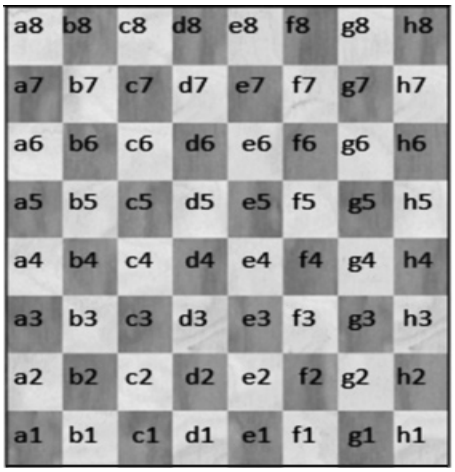

• Every square on the board has an "address" made up of a letter and a number.

Piece Names	Each chessman can also be represented by a symbol, except for the pawn. (Figurine Notation)
King	♔
Queen	♕
Rook	♖
Bishop	♗
Knight	♘
Pawn	**a-h** (We write the file it's on.)

• To make them easy to read, the questions on this test use the figurine piece symbols on the right, above.

• When answering the puzzle questions, remember that white pawns move "up" the diagrams. Black pawns move "down" the diagrams.

At right are two sample moves.

If you look closely at the diagrams in the questions below, you'll see that the frame around the diagram labels the ranks (1-8) and files (a-h) to help you.

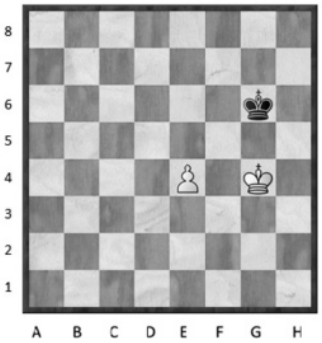

White has just played **e4**.

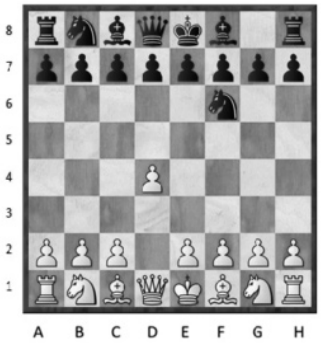

Black has just played ... **Nf6**.

#1.

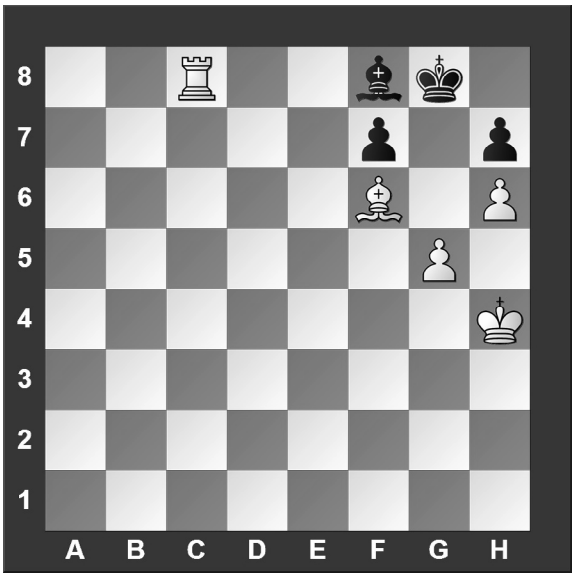

Black to move

What term best describes this situation?

a) Black is in checkmate.
b) Black is in stalemate.
c) Black is in check.
d) None of the above.

#2.

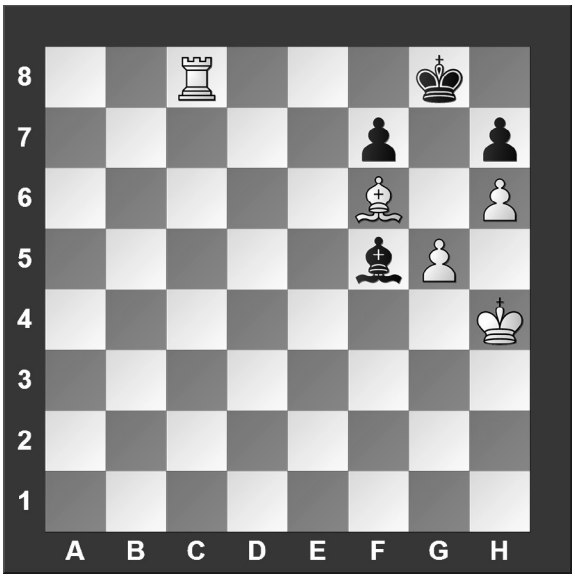

Black to move

What term best describes this situation?

a) Black is in checkmate.
b) Black is in stalemate.
c) Black is in check.
d) None of the above.

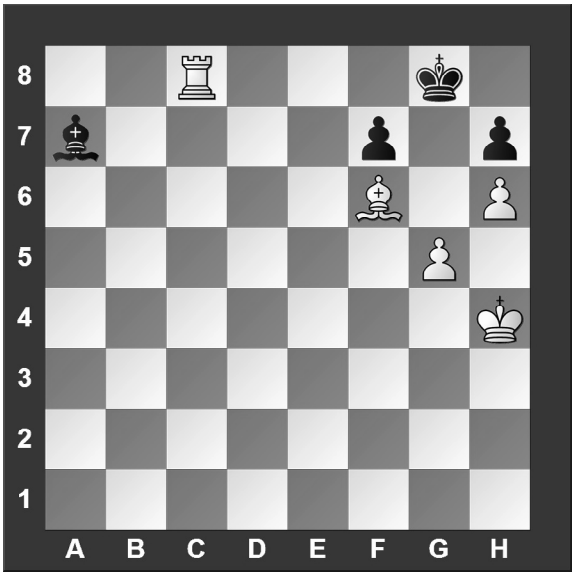

#3 Black to move.

What term best describes this situation?

a) Black is in checkmate.
b) Black is in stalemate.
c) Black is in check.
d) None of the above.

#4.

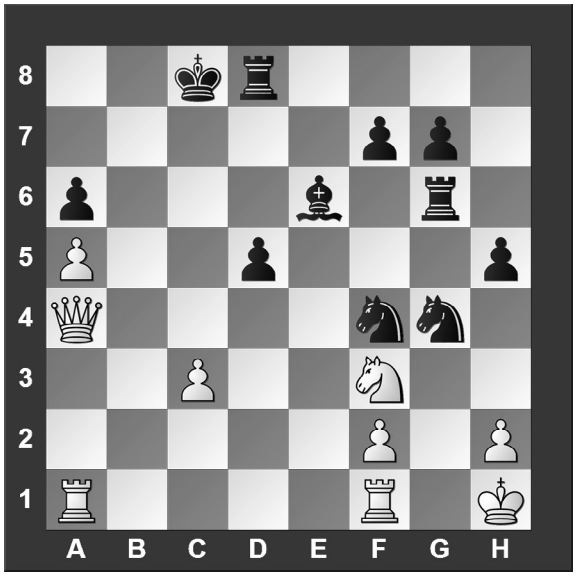

Which side has material advantage?

a) White
b) Black
c) It's even.
d) It's not possible to tell without knowing who is to move.

#5.

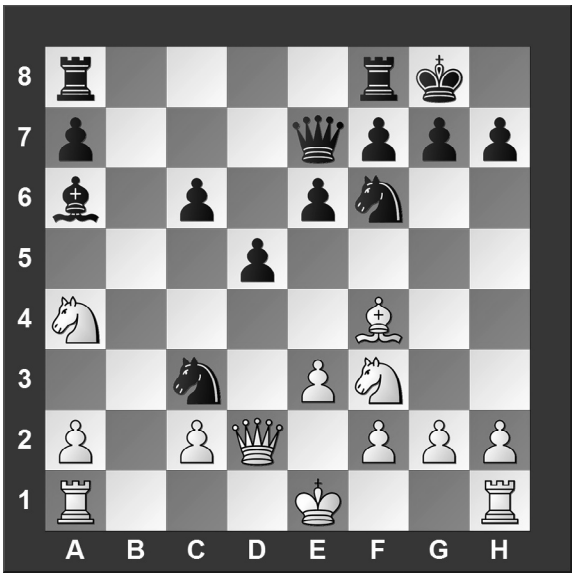

White to move

Which move below is possible for White?

a) Short Castle .
b) Long Castle.
c) To capture the knight.
d) Move the king.

#6.

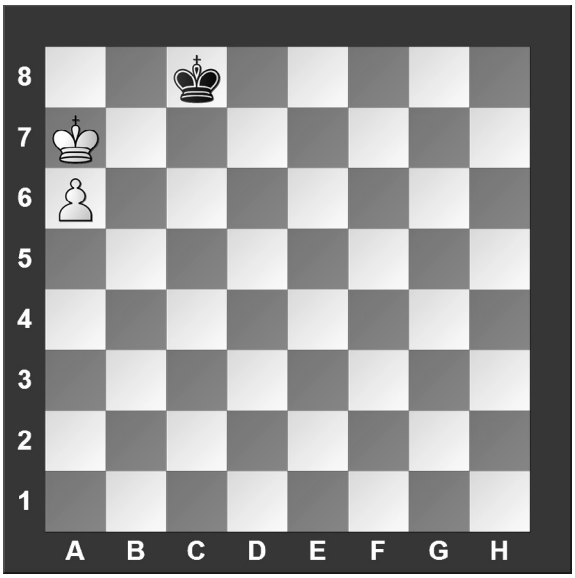

White to move

With the best play, what is the outcome of the game?

a) White wins.
b) Black wins.
c) It is a draw.
d) It is not possible to tell.

#7.

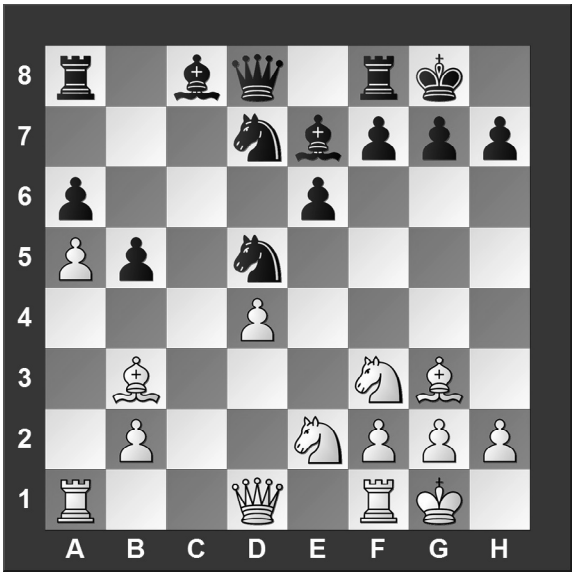

White to move

Black just played b7 to b5. Which pawn can be captured?

a) Black's e-pawn
b) Black's b-pawn
c) Black's g-pawn
d) White can't capture a pawn.

#8.

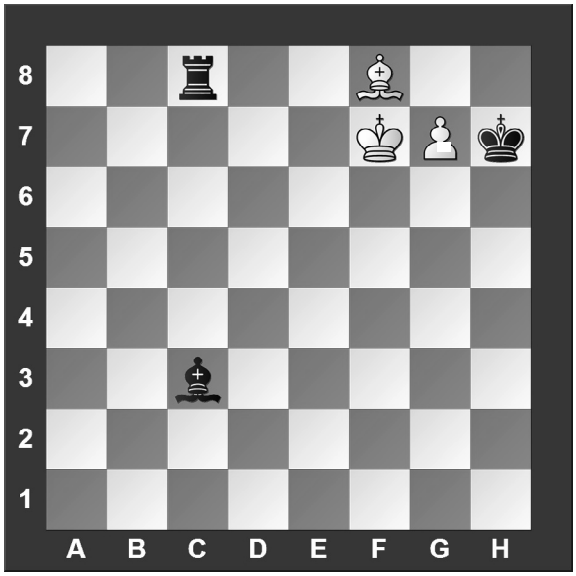

White to move

What piece should White promote to?

a) Queen.
b) Knight.
c) Rook.
d) Bishop.

#9.

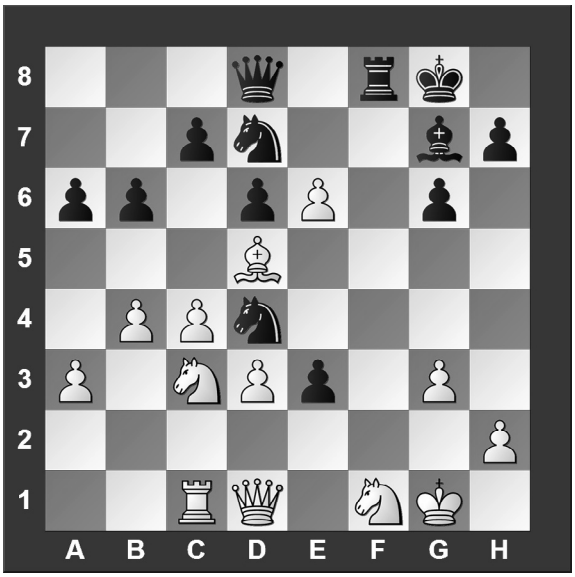

White to move

What is White's best move?

a) **e×d7**
b) **e7**
c) ♘×**e3**
d) ♘**e2**

#10. White to move

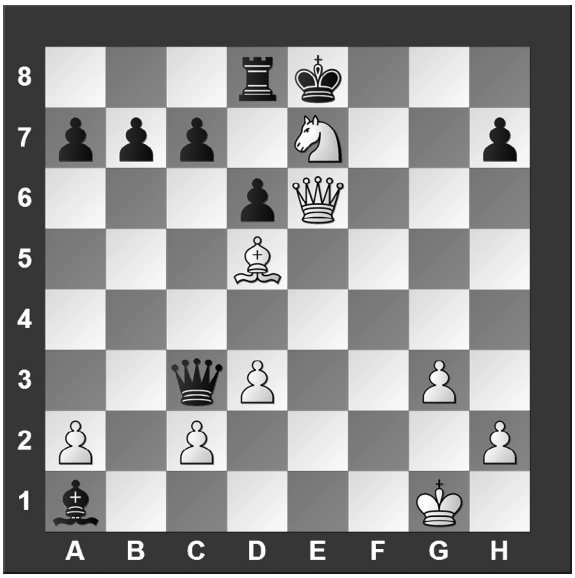

If White can checkmate Black in one move, what's the right move?

a) ♘**g6**
b) ♕**f7**
c) ♕**g8**
d) ♘**f5**

#11. White to move

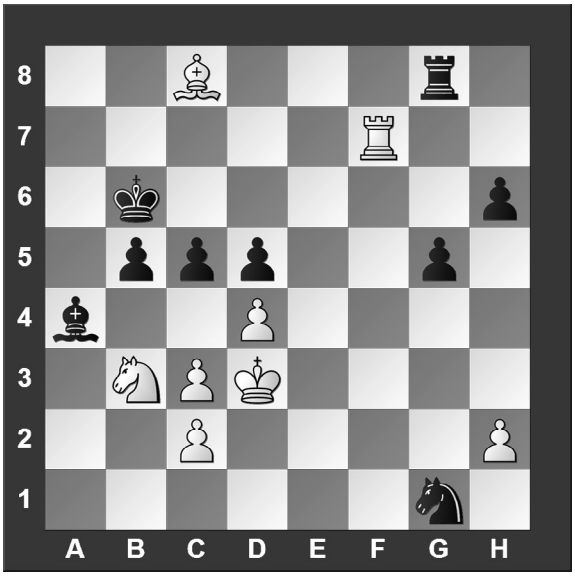

If White can checkmate Black in two moves, what's the *first* move?

a) **d×c5**
b) ♖**b7**
c) ♘×**c5**
d) ♖**f6**

#12. White to move

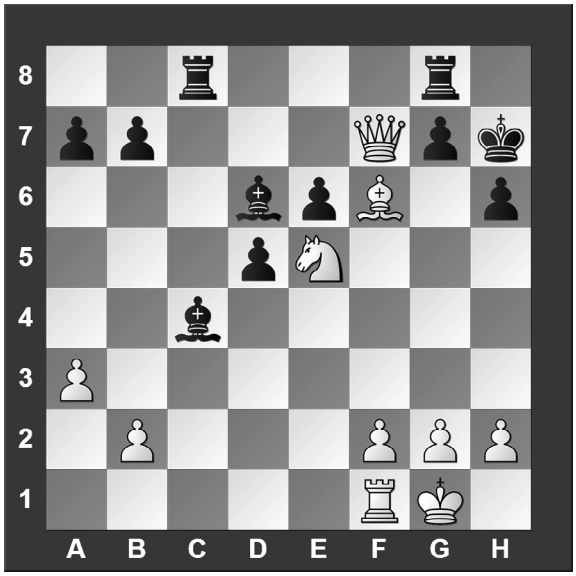

What is White's best move?

a) ♘**d7**
b) ♘×**c4**
c) ♕×**e6**
d) ♕**g6**

#13. White to move

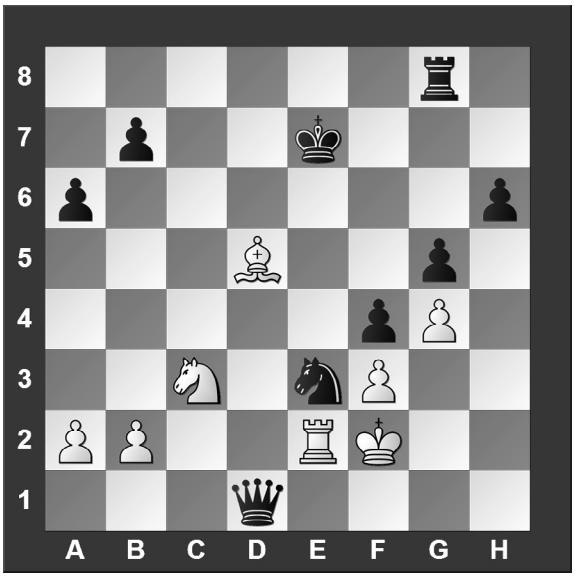

What piece should White capture?

a) Black's queen
b) Black's knight
c) Black's rook
d) Black's pawn

#14. White to move

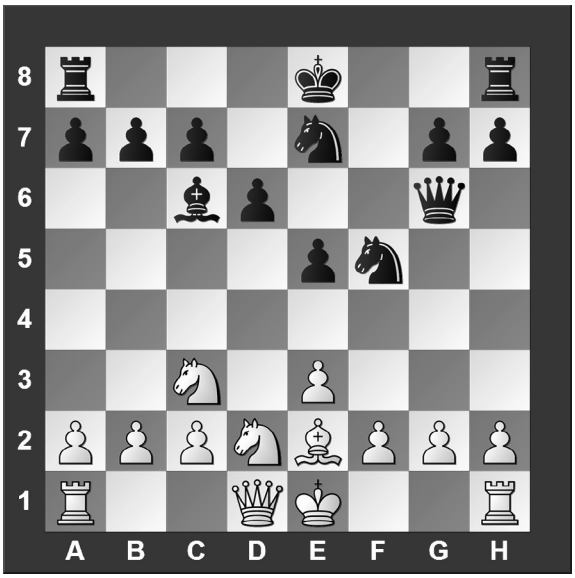

What is White's best move?

a) **e4**
b) ♘**c4**
c) ♗**h5**
d) ♗**f3**

#15. White to move

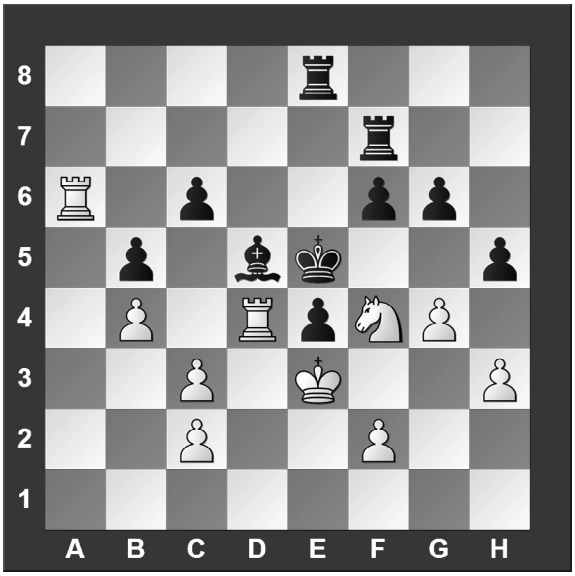

If White can checkmate Black in two moves, what's the first move?

a) ♖×**d5**
b) ♘×**g6**
c) ♖×**e4**
d) **c4**

#16. White to move

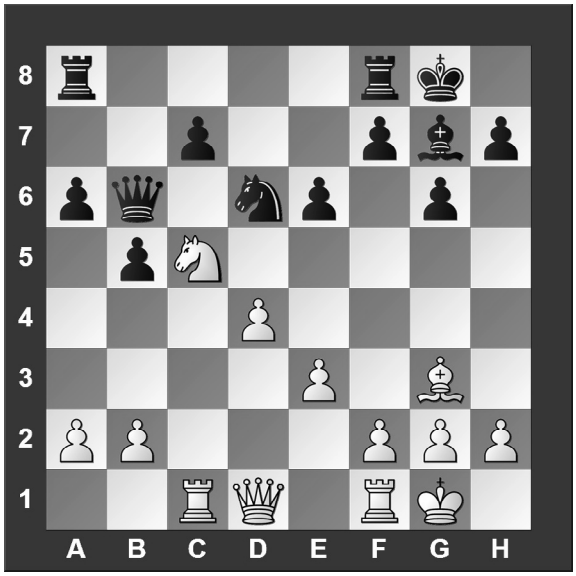

What is White's best move?

a) ♘**d7**
b) ♗×**d6**
c) ♕**f3**
d) **e4**

#17. White to move

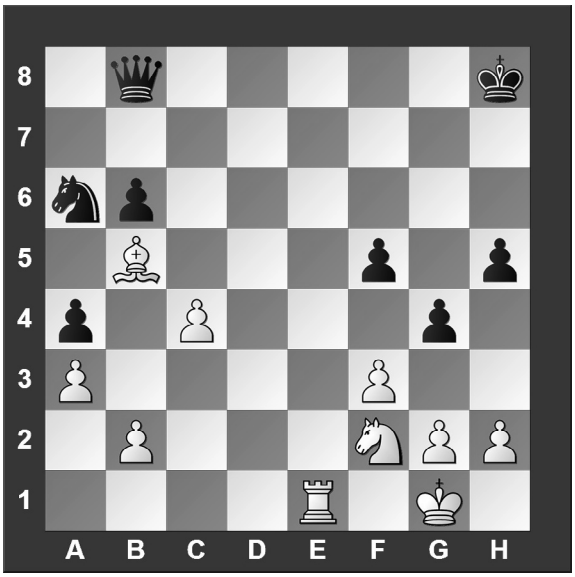

What is White's best move?

a) ♖e8
b) ♗×a6
c) f×g4
d) ♗×a4

#18. White to move

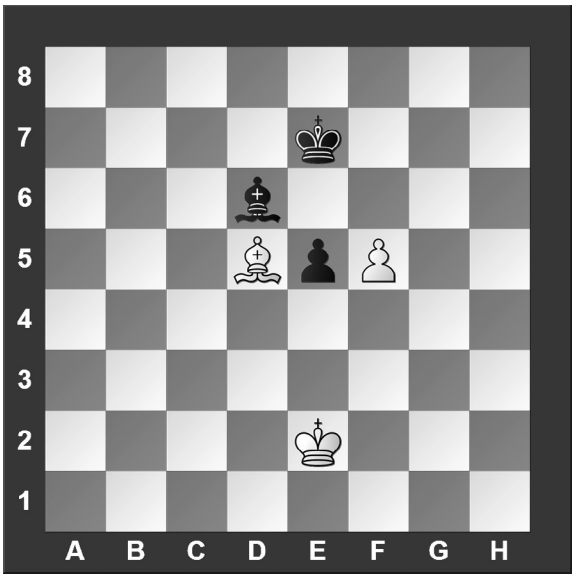

With the best moves, what is the outcome of the game?

a) White wins.
b) Black wins.
c) It is a draw.
d) It is not possible to tell.

#19. White to move

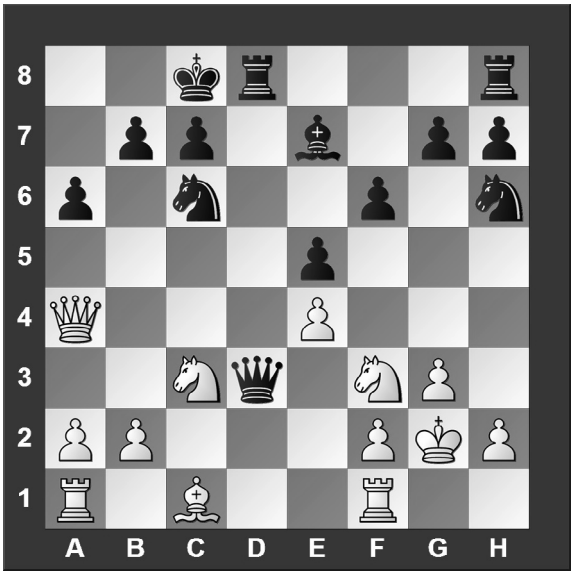

What is White's best move?

a) ♖d1
b) ♗×h6
c) ♘d5
d) ♘e1

#20. White to move

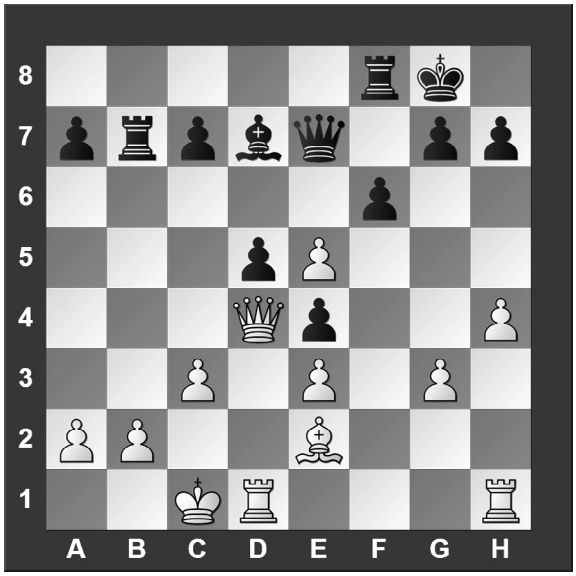

What is White's best move?

a) e×f6
b) ♗a6
c) c4
d) ♕×d5

University Interscholastic League
A+ Chess Puzzle Contest
2018-2019 Fall/Winter District — Grades 4 & 5

ANSWER KEY

Test

1. B
2. C
3. A
4. A
5. C
6. C
7. B
8. A
9. B
10. A
11. A
12. D
13. A
14. C
15. A
16. A
17. A
18. C
19. A
20. D

Tiebreaker

1. D
2. C
3. B
4. A
5. A
6. A
7. D
8. A